Flashback 4

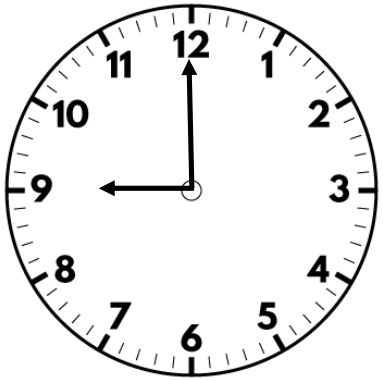

1) What is 4 x 3?

2) Calculate 8 x 3

3) Multiply three by eleven

4) Write down an even 3 digit number using the following digits: 1 3 8

White Rose Maths

Flashback 4

1)

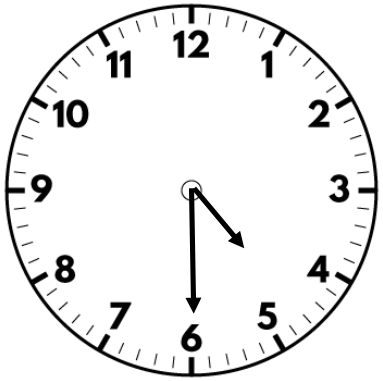

What is 10 less than 578

2) What is 44 ÷ 4?

3) Divide 363 by 3

4) Compare using <, > or =

4 x 6 ◯ 8 x 3

White Rose Maths

Flashback 4

1)

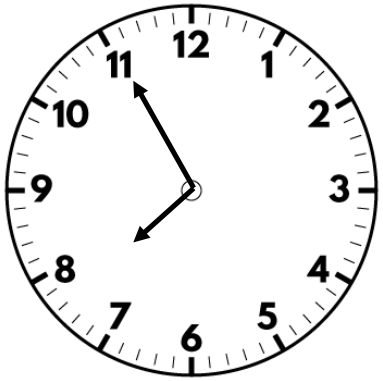

If 4 x 3 = 12, what is 4 x 30?

2) Calculate 5 x 7

3) If one tricycle has 3 wheels, how many wheels do 8 tricycles have?

4) Work out 273 + 125

White Rose Maths

Flashback 4

1)

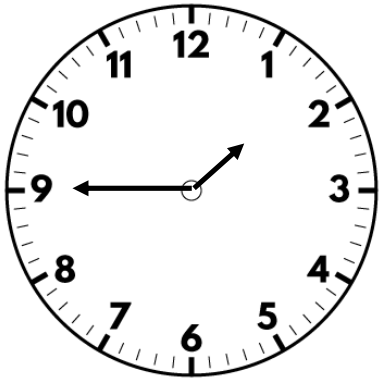

If 5 x 2 = 10, what is 50 x 2?

2) What is 64 ÷ 8?

3) Multiply eight by three

4) Find the sum of 289 and 130

White Rose Maths

Flashback 4

1)

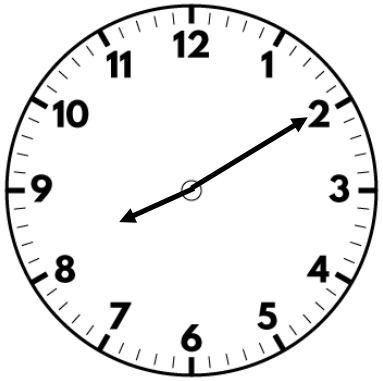

If 11 x 5 = 55, what is 22 x 5?

2) Work out 8 x 11

3) Divide 64 by 8

4) Ruby saves £298

She spends £75 on guinea pig toys.

How much money does she have left?

White Rose Maths